REPRESENTING PERCENTS

* Represent the given percents on the grid. Use pencil crayon to lightly shade them in.

① 3 %

② 28 %

③ 89 %

④ $\frac{1}{4}$ %

⑤ $\frac{2}{3}$ %

⑥ $\frac{5}{8}$ %

⑦ 0.9 %

⑧ 0.4 %

⑨ 0.8 %

⑩ 237 %

Blank Decim. Squares for Hundredths

Blank Decimal Squares for Hundredths

(11) 175 %

(12) $77\frac{1}{3}$ %

(13) $15\frac{3}{8}$ %

(14) $2\frac{1}{5}$ %

(15) 15.7 %

(16) 68.5 %

(17) 1.25 %

(18) $258\frac{2}{3}$ %

(19) 194.75 %

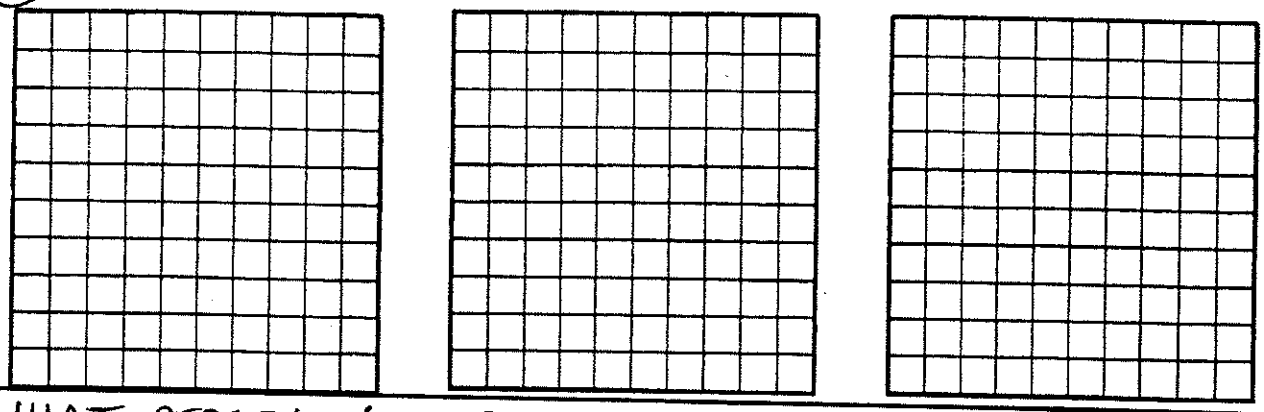

WHAT PERCENT IS REPRESENTED BY THE GRIDS ?

(1)

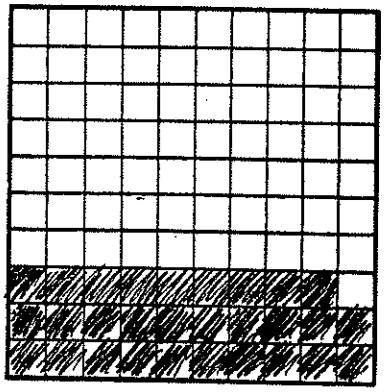

(2)

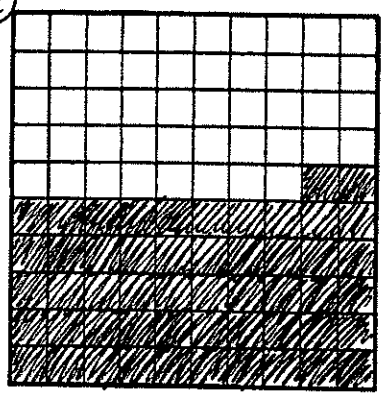

(3)

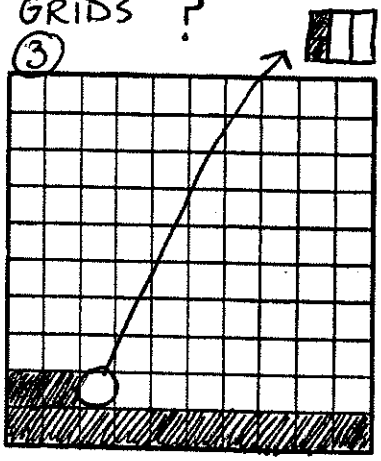

(4)

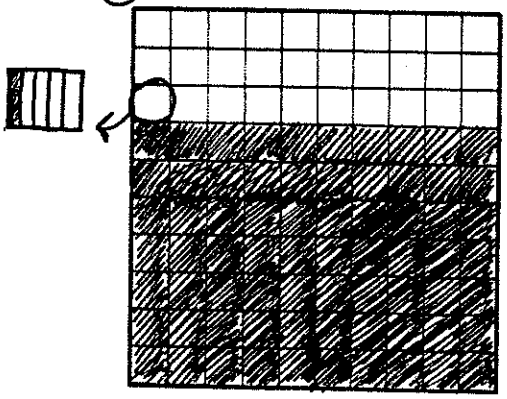

(5)

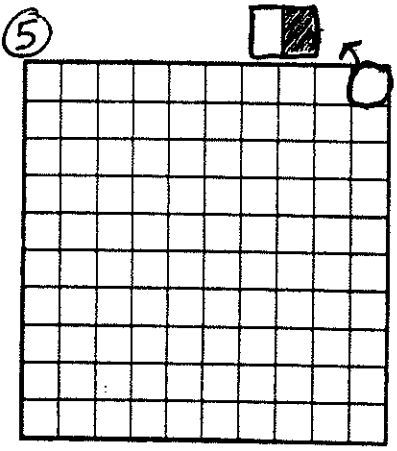

(6)

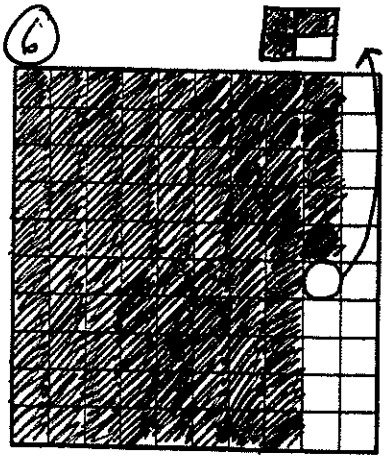

(7)

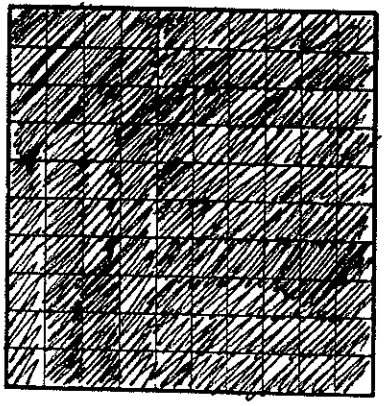

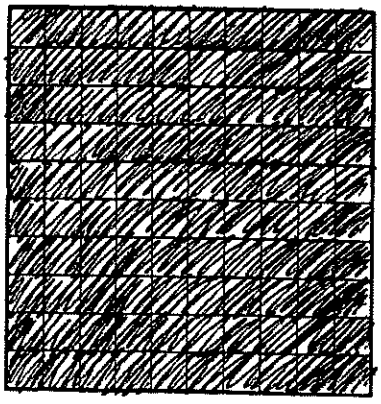

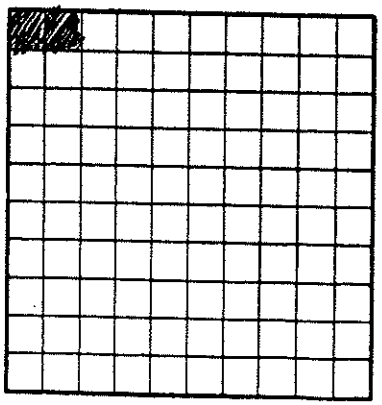

Blank Decim Squares for Hundredths

Blank Decima Squares for Hundredths

8

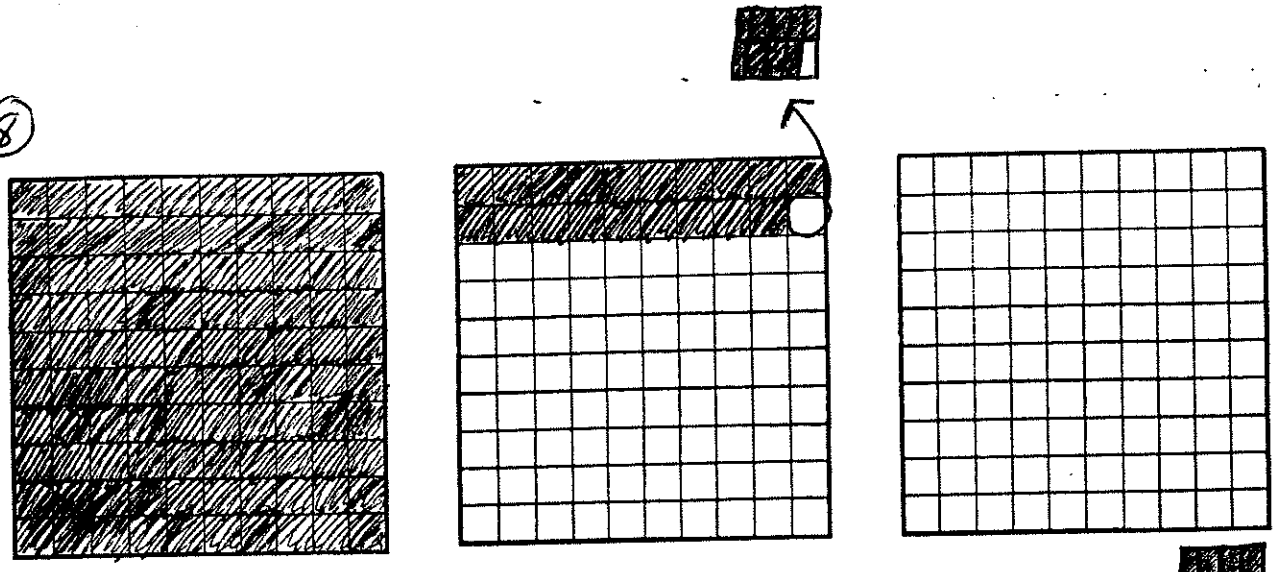

9

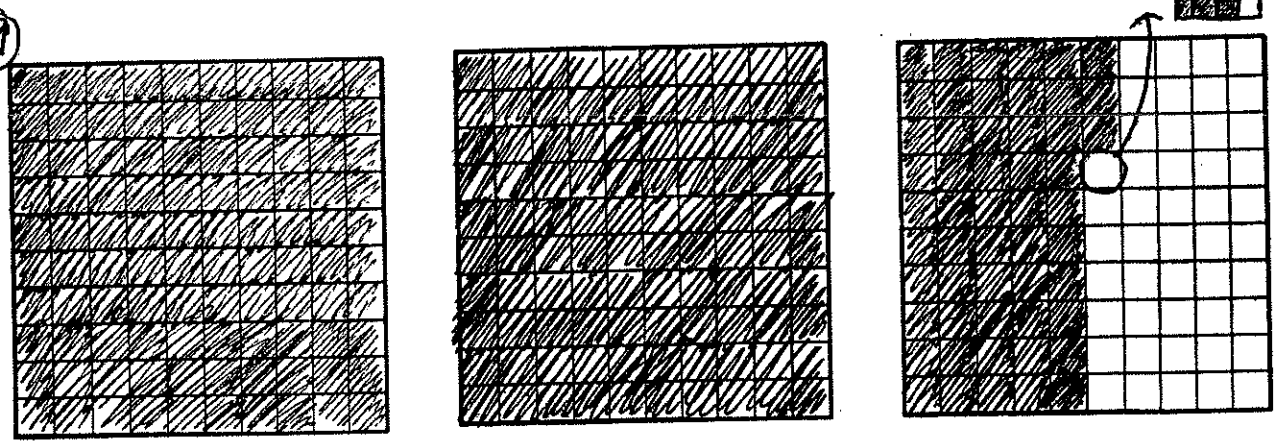

10

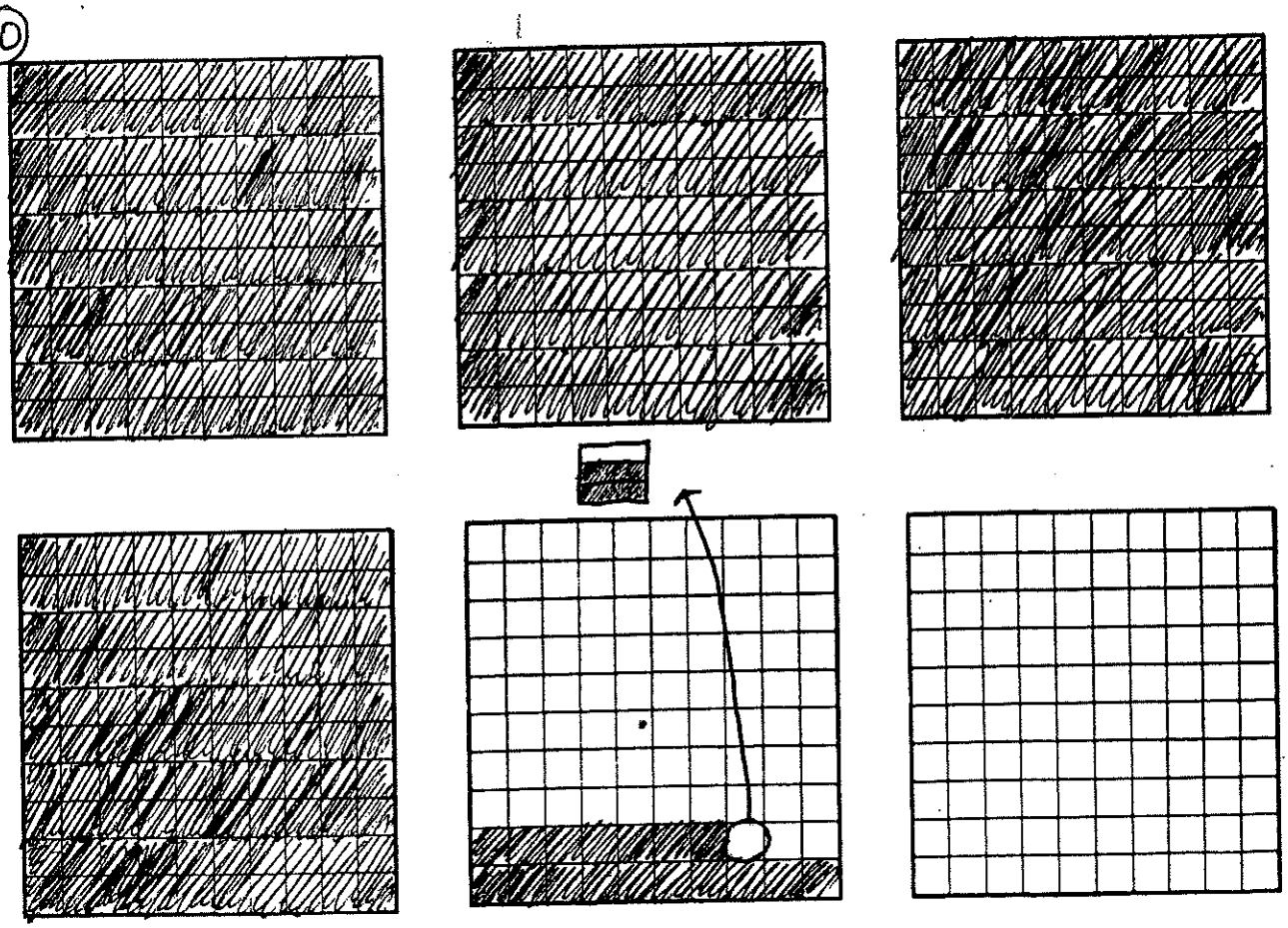